Write a fraction in three different ways

Fill in the blanks in the following chart. Fractions Worksheets

#	Fraction	In words	Draw it
1.	$\frac{1}{3}$		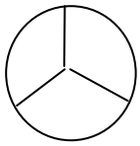
2.		Three fifth	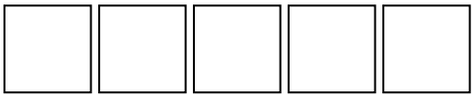
3.		Half	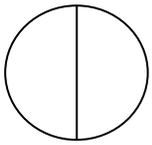
4.	$\frac{4}{5}$		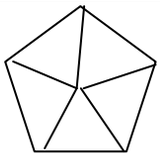
5.		One whole	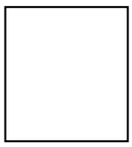
6.	$\frac{5}{6}$		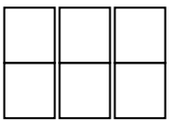
7.		Three eighth	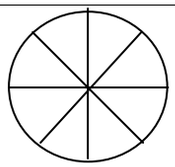
8.	$\frac{1}{7}$		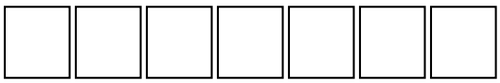
9.	$\frac{3}{4}$		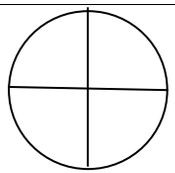
10.		Seven eighth	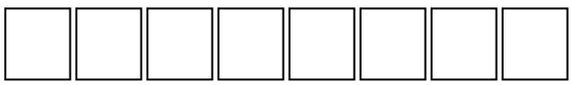