Mixed numbers worksheets – 1

Writing mixed number and improper fraction by looking at shapes

Given the drawings and your job is to write an improper fraction and a mixed number for the colored shapes. First one is done as an example.

Shapes	Improper Fraction	Mixed Number
1) 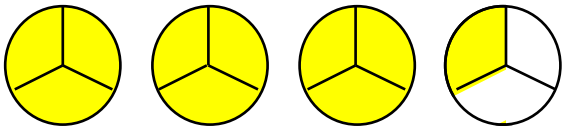	$\frac{10}{3}$	$3\frac{1}{3}$
2) 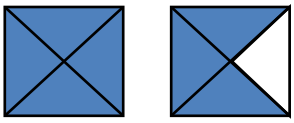		
3) 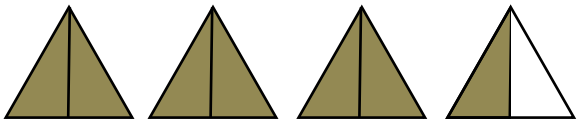		
4) 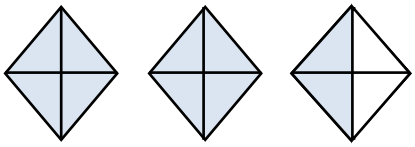		
5) 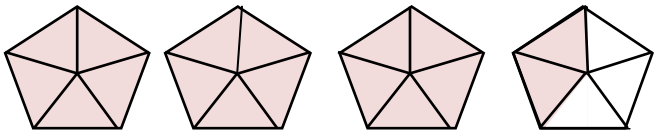		
6) 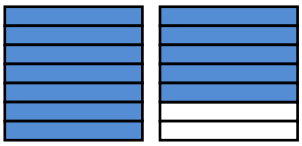		
7) 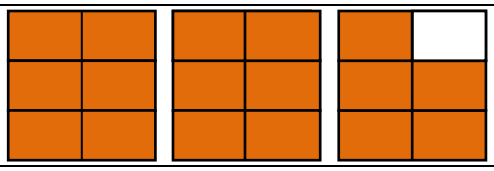		
8) 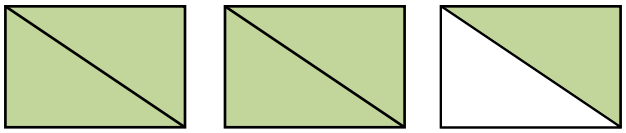		
9) 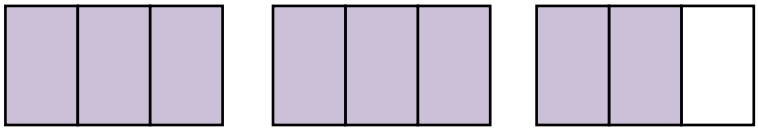		
10) 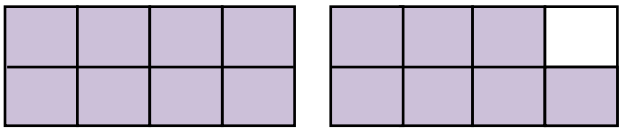		